Schofield & Sims First Mental Arithmetic

# Entry test B

| Name: | |
|---|---|
| Class: | Date: |

ANSWER

**1** Write eighteen as a number.

**2**

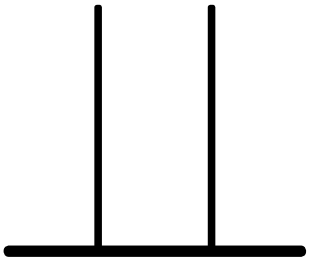

Draw beads for **23**

**3** How many tens in **47**? tens

**4** How many units in **53**? units

**5** **5 + 3**

**6** 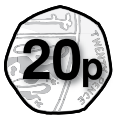

**– 4p** p

**7** Write the number that is **1** more than **4** tens and **6** units.

Write **<** or **>** to make the number sentences true.

**8** **29** ■ **31**

**9** **92** ■ **13**

**10** What number is half of **16**?

ANSWER

**11** **6 × 2**

**12** **40 ÷ 5**

**13**

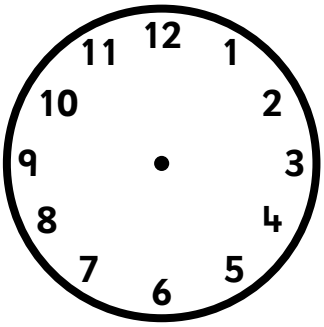

Draw hands to show half past **9**

**14**

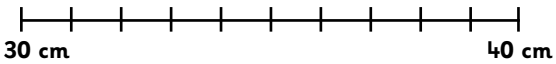

Put an arrow at **38 cm**.

**15** Sketch a pentagon.

**16** Write the next odd number after **143**

**17** What is double **14**?

ANSWER

**18**

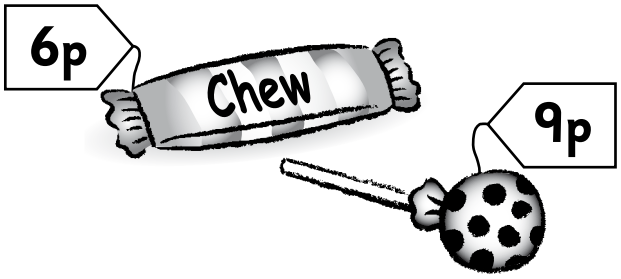

■ **– 6 = 48**

**19** How much change from **20p** for a lolly at **9p** and a chew for **6p**? p

**20** **8 +** ■ **= 20**

**21** ■ multiplied by **2** is **18**

**22** How much is five **5p** coins? p

**23** **30** shared by **5** is

**24** A quarter of **12** is

**25** Three-quarters of **12** is

**26** The product of **10** and **10** is

**27**

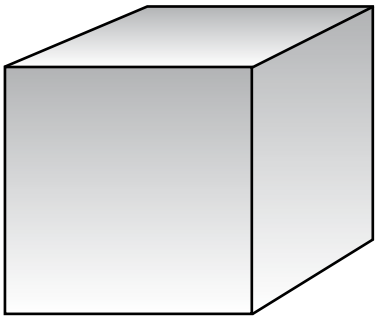

Write the name of this shape.

ANSWER

**28** Write the numbers from **1** to **20** onto the diagram.

| | Even | Not even |
|---|---|---|
| Numbers greater than **9** | | |
| Numbers not greater than **9** | | |

**29** Peter has **14** metres of rope. He cuts the rope in half. How long is each piece? m

**30**

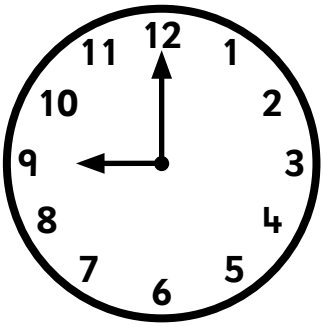

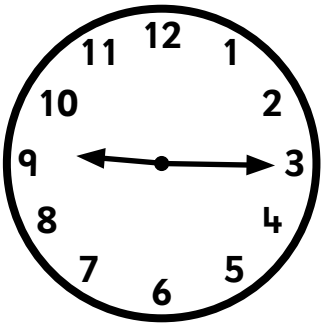

Look at the two clocks.

How far has the minute hand turned? Write whole, half or quarter turn.

ANSWER

**31** Write four hundred and ninety-two in figures.

**32** **93 – 50**

**33** **66 + ☐ = 96**

**34** Subtract **70 g** from **97 g**. g

**35** Which is larger, **58** or **85**?

**36** **42 – ☐ = 37**

**37** **35 ÷ 5**

**38** **☐ + 60 = 100**

**39** **8 × ☐ = 16**

**40** Divide **14** by **2**

**41**

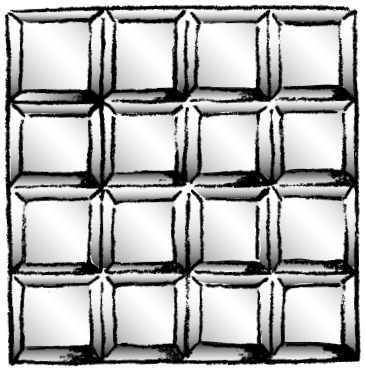

There are **16** squares of chocolate.

How many squares in three-quarters of the chocolate? squares

ANSWER

**42**

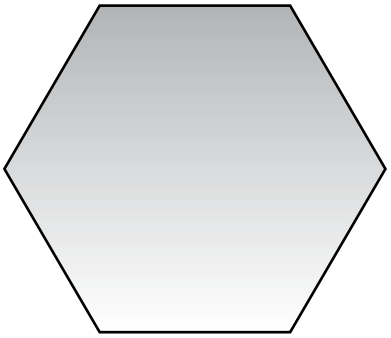

Write the name of this shape.

**43** How many right angles are there in the shape above?

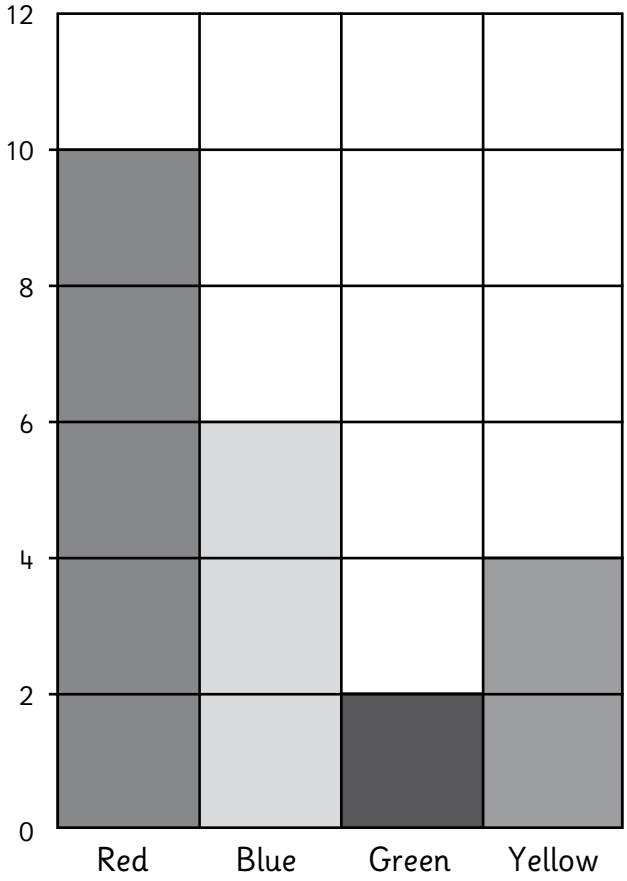


**44** Which is the most popular colour?

**45** How many more did blue score than green?

*From: **First Mental Arithmetic Teacher's Guide** by Ann Montague-Smith (ISBN 978 07217 1210 9). Copyright © Schofield & Sims Ltd, 2012. Published by Schofield & Sims Ltd, Dogley Mill, Fenay Bridge, Huddersfield HD8 0NQ, UK (www.schofieldandsims.co.uk). **This page may be printed or photocopied for use within your school or institution only.***