# Check-up 4

## Measurement, Geometry and Statistics

**4** ANSWER

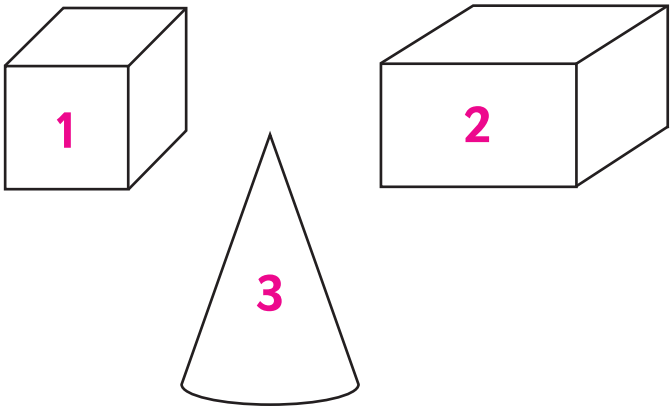


**1** Which shape is a cube?

**2** Which shape is a cone?

**3** Which shape is a cuboid?

**4**

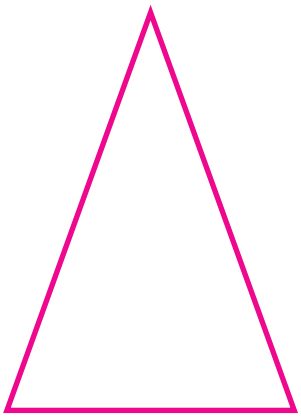

Draw the line of symmetry.

**5**

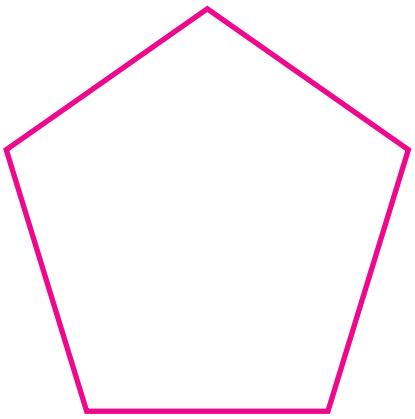

Draw a line of symmetry.

**6** Sort the numbers from **1** to **20** onto the diagram.

| | **2**-digit numbers | Not **2**-digit numbers |
|---|---|---|
| Odd | | |
| Not odd | | |

**7** What is the next odd number after **20**?

**8** What is the next not-odd number after **20**?

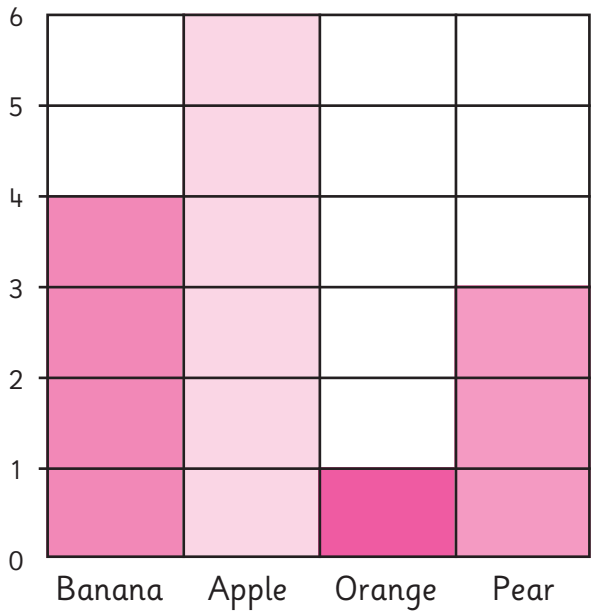

Answer the questions about this block graph.

**9** Which is the favourite fruit?

**10** Which fruit do the children like least?