# Adding 3

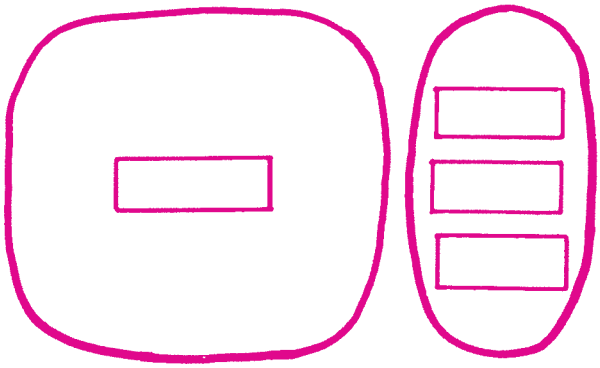

1 + 3 = ☐

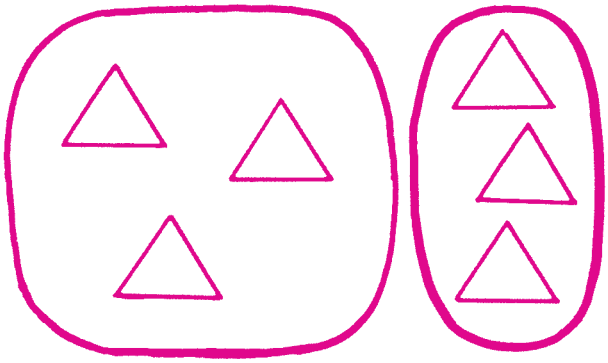

3 + 3 = ☐

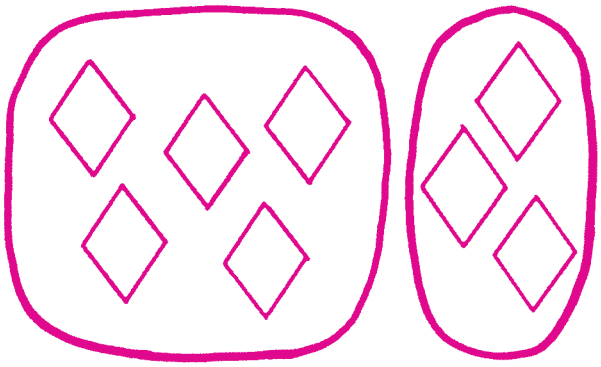

5 + 3 = ☐

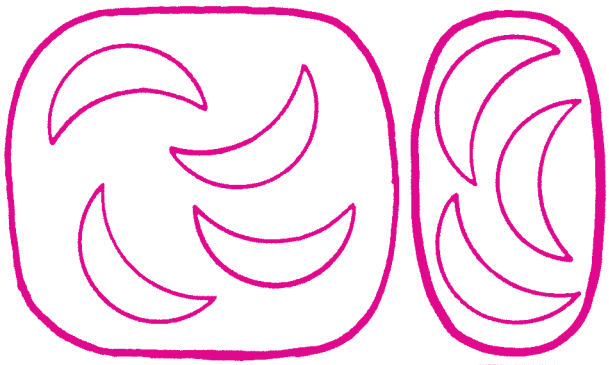

4 + 3 = ☐

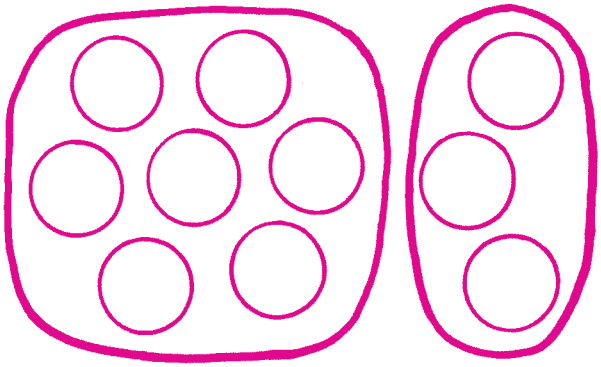

☐ + ☐ = ☐

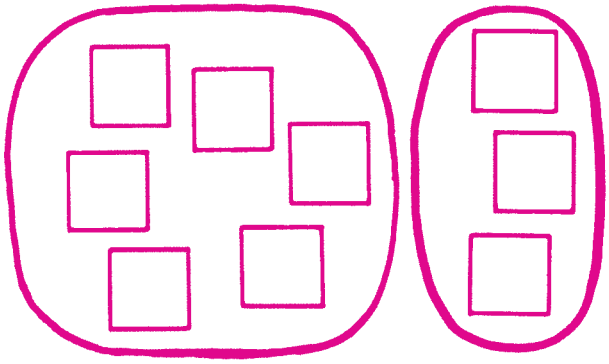

☐ + ☐ = ☐

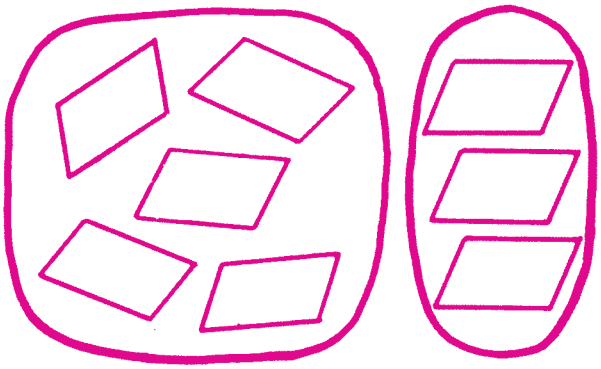

☐ + ☐ = ☐

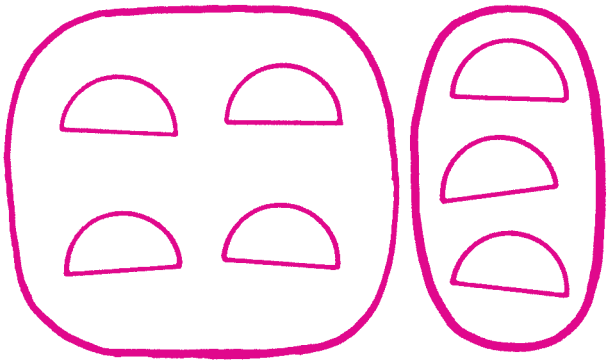

☐ + ☐ = ☐