Coordinates

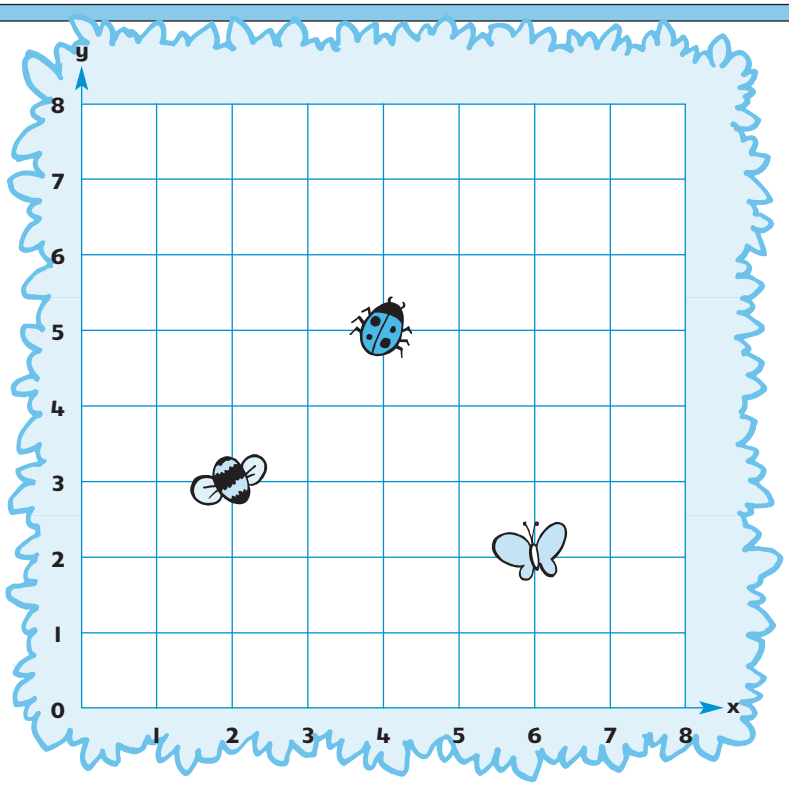

1. **a.** Where is the bee?

(,)

b. Where is the ladybird?

(,)

c. Where is the butterfly?

(,)

2. Place these space creatures on the space ship grid in the places shown.

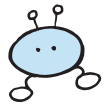
(**2**, **3**)

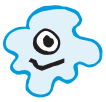
(**4**, **7**)

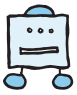
(**6**, **5**)

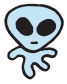
(**7**, **2**)

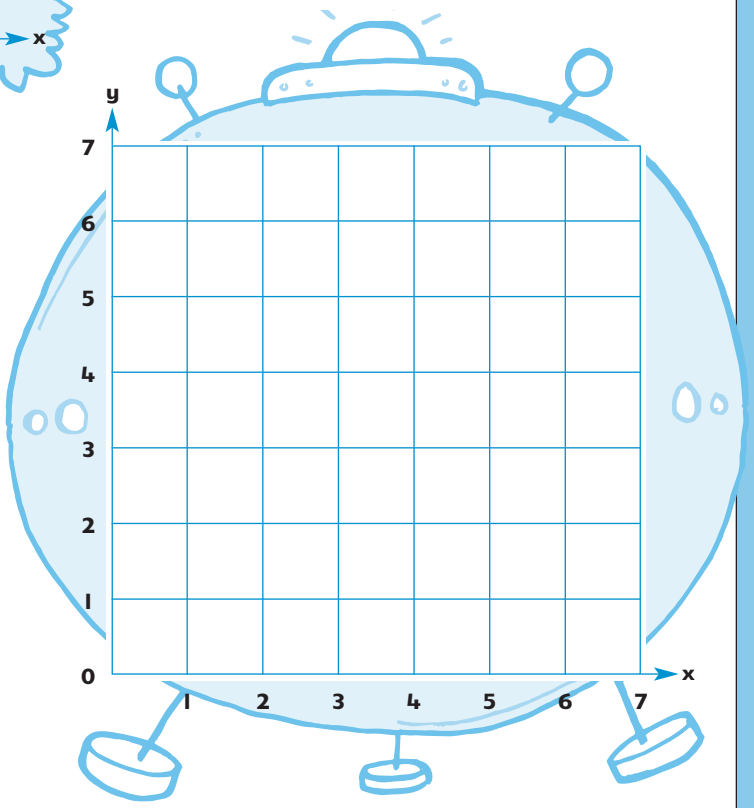

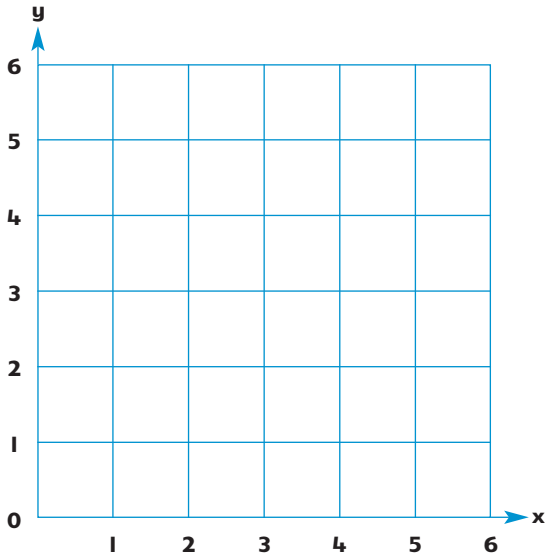

3. Draw dots to show the coordinates:

A (**1**, **4**) B (**1**, **5**) C (**6**, **5**) D (**6**, **4**)

E (**4**, **4**) F (**4**, **1**) G (**3**, **1**) H (**3**, **4**)

Join the dots in alphabetical order A to H and then back to A.

What letter have you drawn? _____