Section 1 Session 3

A

1

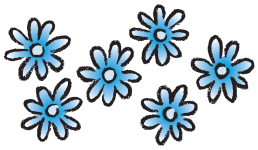

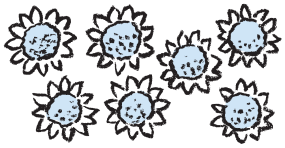

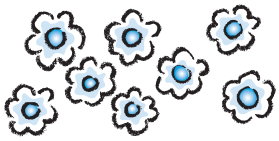

Count how many. Write the number.

2

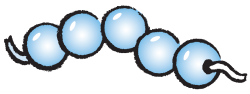

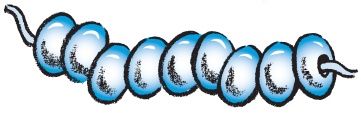

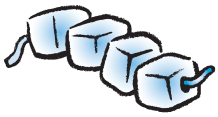

Count the beads. Write the number that is 1 more.

3 Write the total.

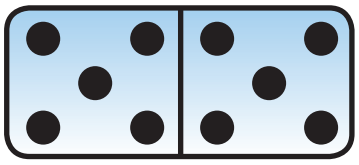

5 + 5 = ☐

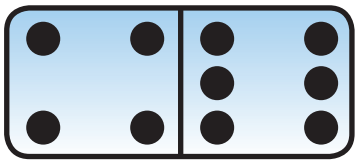

4 + 6 = ☐

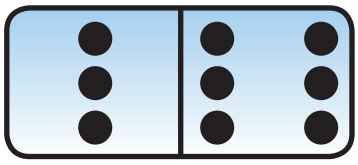

3 + 6 = ☐

B

4

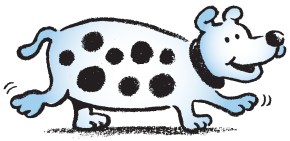

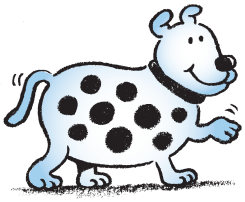

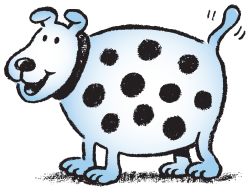

Count the dots. Write the number.

5

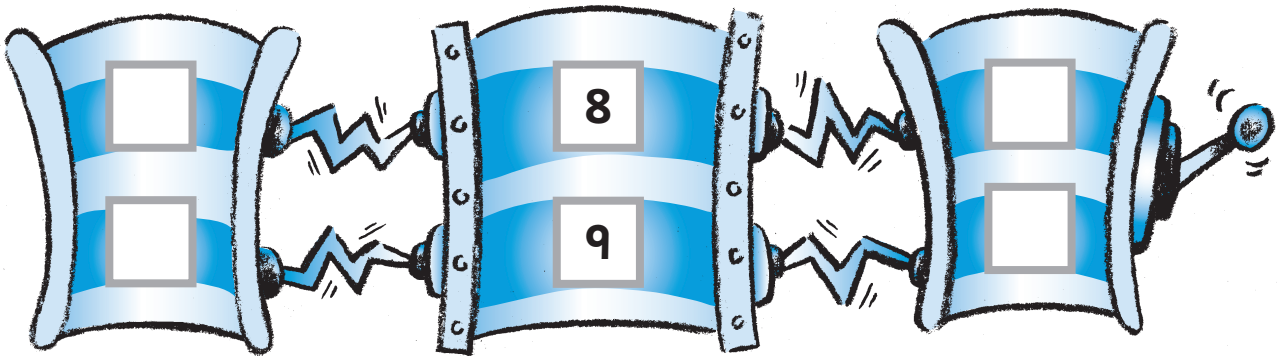

Write the missing numbers.

1 less

1 more

6

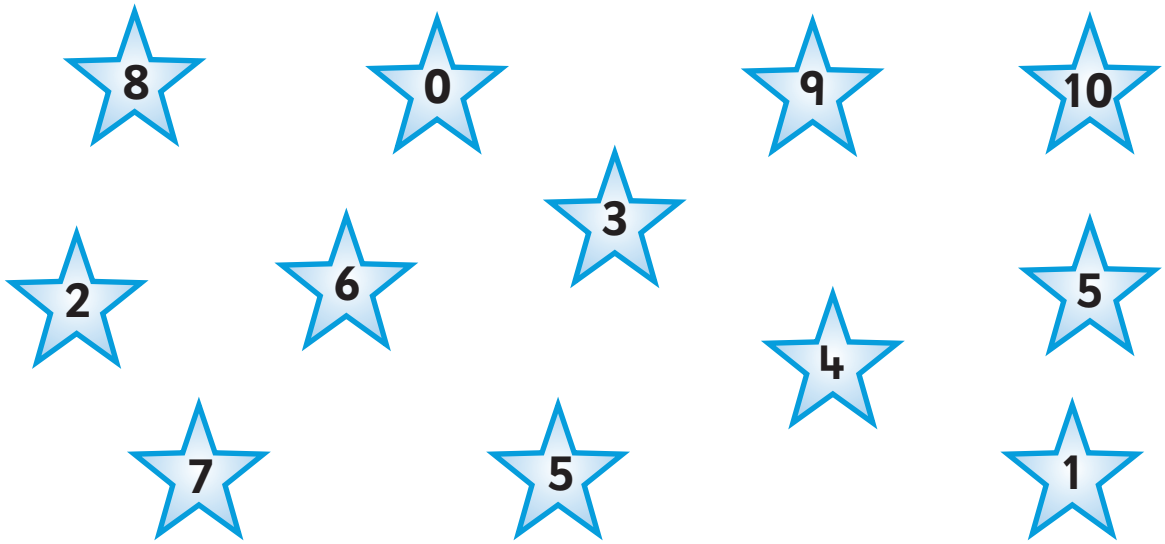

Draw a line to join stars which make a total of 10.

C

7

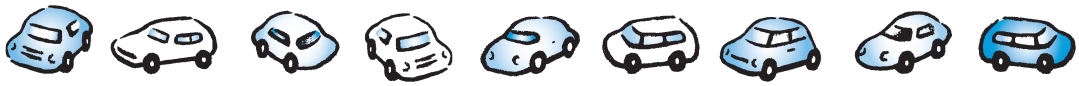

Count these. Write the number.

8 Write the answers.

1 more than **6** is ☐

1 less than **10** is ☐

9

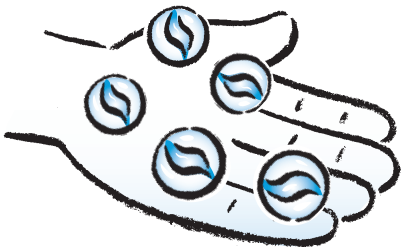

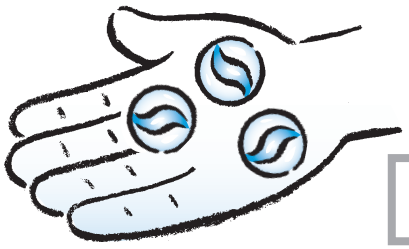

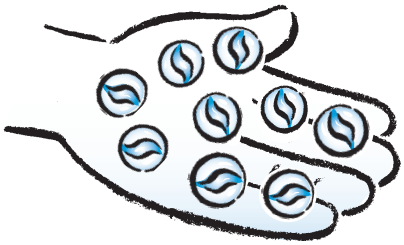

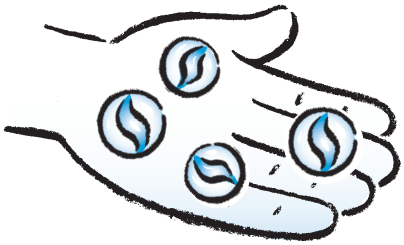

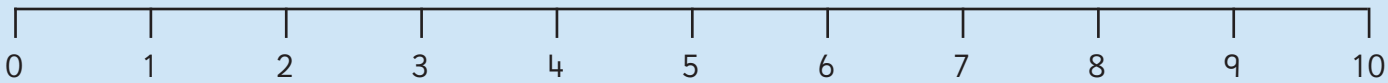

Write how many more to make 10.