Check-up 1 Geometry

Session Focus
Matching shapes to their pictures
Right angles

A

ANSWER

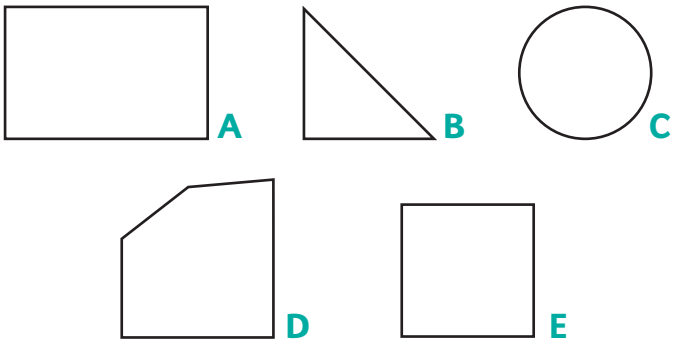

Name these **2-D** shapes.

1	A	rectangle
2	B	triangle
3	C	circle
4	D	pentagon
5	E	square

Write how many right angles.

6	A	4
7	B	1
8	C	0
9	D	2
10	E	4

B

ANSWER

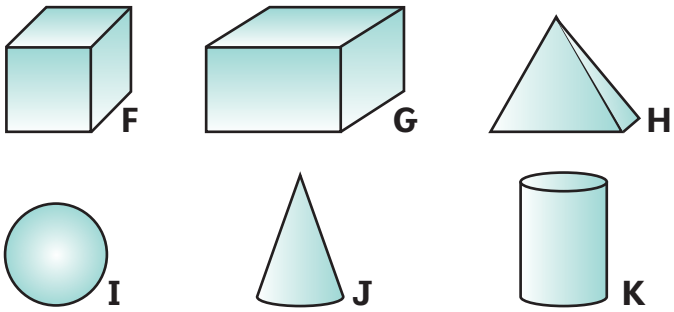

Write the names of the **3-D** shapes.

1	F	cube
2	G	cuboid
3	H	pyramid
4	I	sphere
5	J	cone
6	K	cylinder

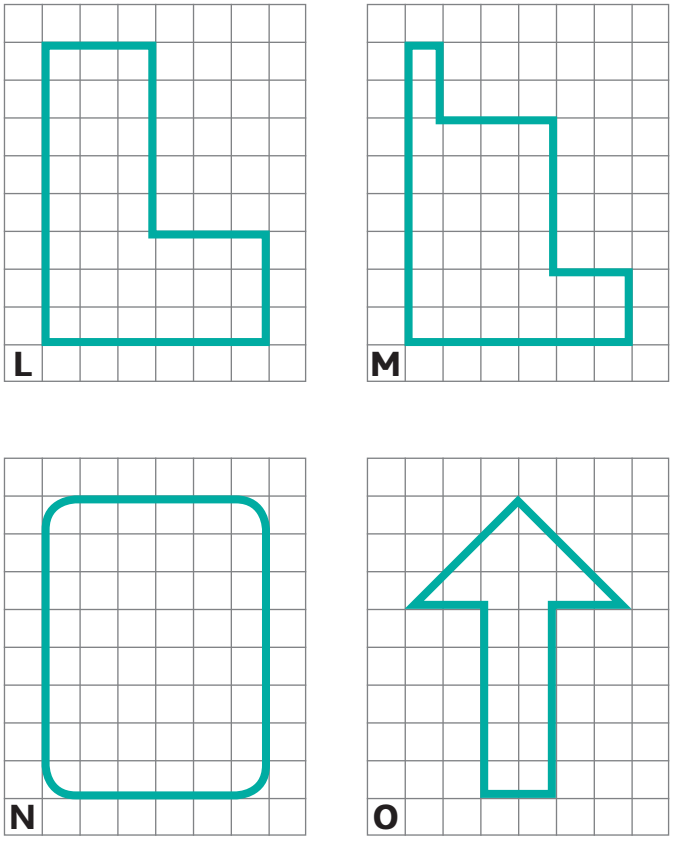

How many right angles inside these shapes?

7	L	5
8	M	6
9	N	0
10	O	3