More practice

Set out these questions yourself to answer them.

7 35 + 54 = ?

	T	U
+		

8 65 + 23 = ?

	T	U
+		

9 38 + 41 = ?

	T	U
+		

Problem solving

10 Ahmed bought a T-shirt costing £23 and a pair of jeans costing £42. What was the total cost?

_____

11 Find the total of 24 and 72.

_____

12 Dina is 23 years old. Her gran is 46 years older than she is. How old is her gran?

_____

13 The height of Li's cat is 23cm. Li's dog is 61cm taller than her cat. What is the height of Li's dog?

_____

14 Sam collects stickers. He has 45 stickers in one book and 52 in another. How many stickers is that altogether?

_____

15 What is the sum of 36 and 62?

_____

How did I find Step 1? ☐ Easy ☐ OK ☐ Difficult