Key Stage 1

Schofield&Sims

Fractions 2

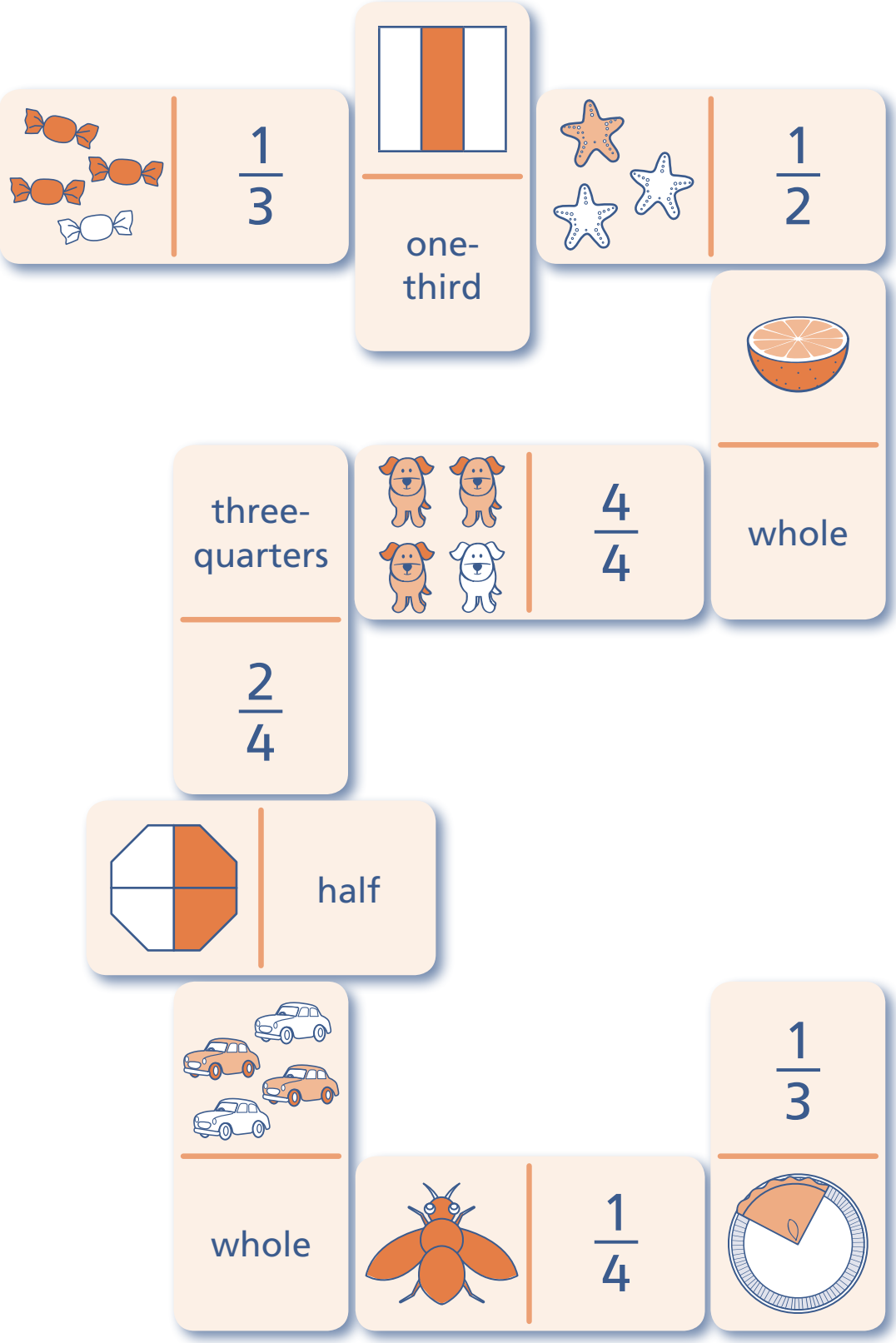

Name _____