Key Stage **2**

Schofield&Sims

Fractions 3

$\frac{1}{10}$

three-quarters

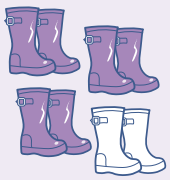

$\frac{1}{4} + \frac{2}{4}$

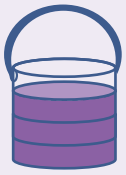

$\frac{6}{6}$

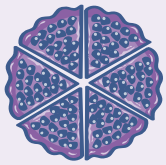

two-fifths

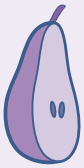

six-tenths

$\frac{1}{2}$

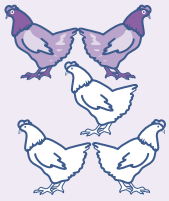

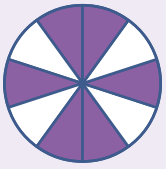

$\frac{6}{10}$

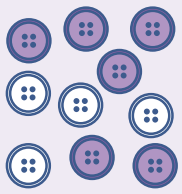

one-third

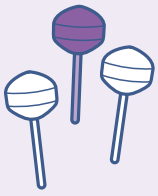

$\frac{2}{8}$

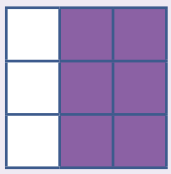

$\frac{1}{4}$

Name _____