Section 1

1

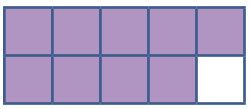

What fraction of the whole shape is purple? _____

1 mark

2 Write the next two numbers in the sequence.

$5\frac{4}{10}$, $5\frac{5}{10}$, $5\frac{6}{10}$, $5\frac{7}{10}$, $5\frac{8}{10}$, _____ , _____

1 mark

3

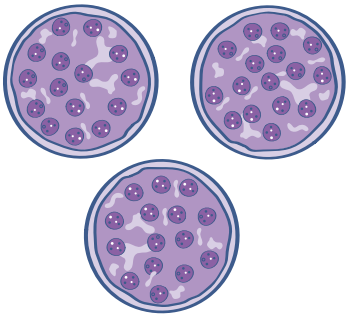

Three pizzas are equally shared between 10 people.

What fraction of a pizza does each get? _____

1 mark

4 7kg ÷ 10 = ____ kg

1 mark

Section 2

5

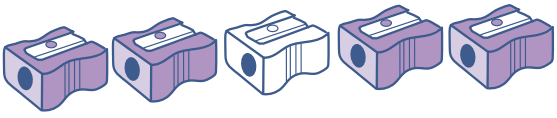

What fraction of these pencil sharpeners are white? _____

1 mark

6

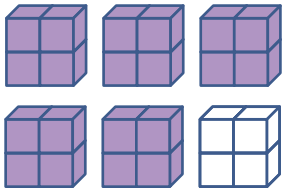

What fraction of the cubes are purple? _____

1 mark

7 What is one-quarter of 8 peanuts? _____

1 mark

8

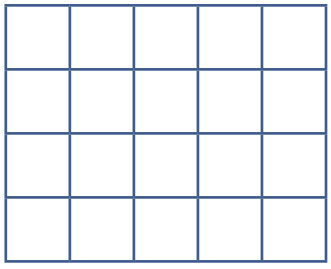

Colour $\frac{2}{5}$ of the 20 squares in this grid.

1 mark