Key Stage **2**

Schofield&Sims

Fractions 5

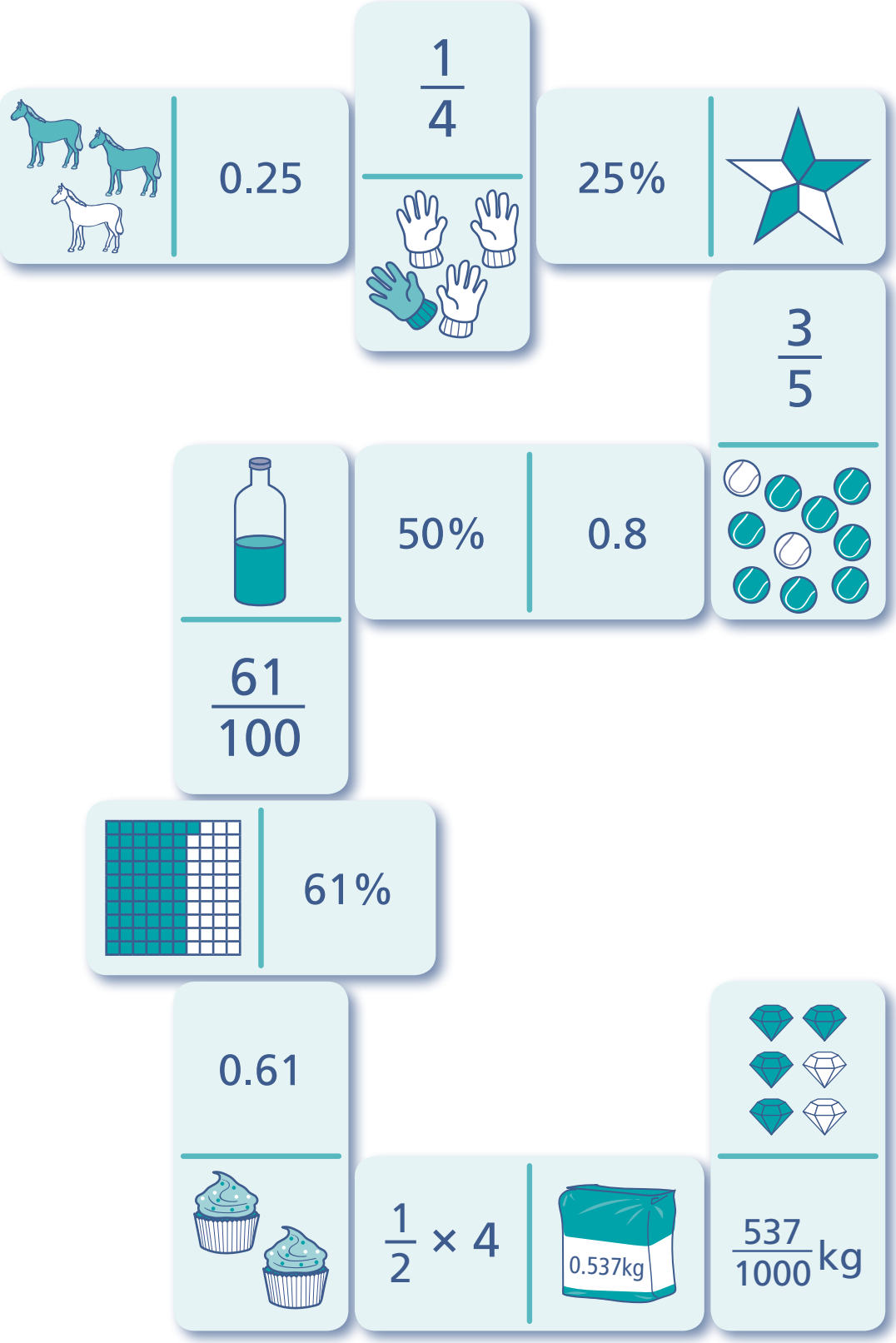

Name _____