Key Stage **2**

Schofield&Sims

Fractions 6

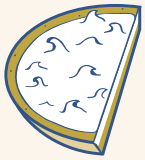

$\frac{4}{5}$

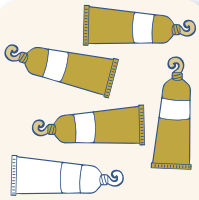

0.8

80%

$\frac{45}{100}$ kg

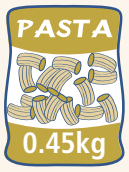

3:1

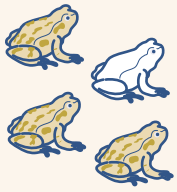

6:2

75%

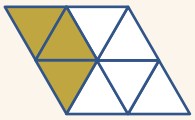

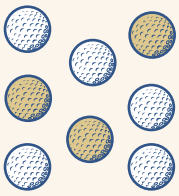

0.375

$\frac{3}{8}$

2:1

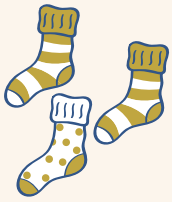

$\frac{2}{3} \times \frac{1}{2}$

26%

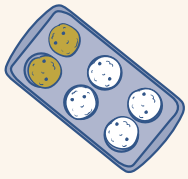

Name _____