Final test

Section 1

1 How many equal parts is a whole split into to make halves? 2 (1 mark)

2

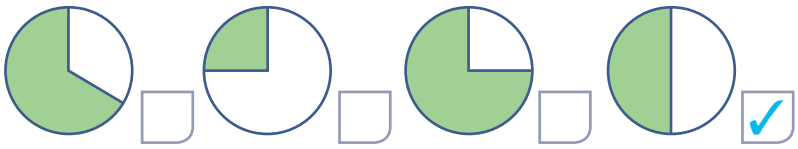

Tick the circle that is half green.

(1 mark)

3

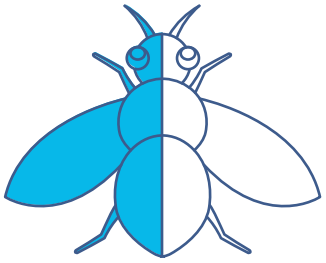

Colour half of the fly.

(1 mark)

4

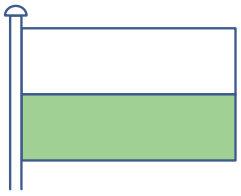

Write one word to describe what fraction of this flag is green. half (1 mark)

5

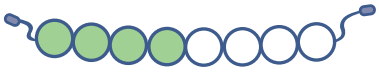

What fraction of the beads are green? $\frac{1}{2}$ Also accept $\frac{2}{4}$ (1 mark)

6

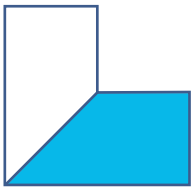

Colour $\frac{1}{2}$ of this shape.

(1 mark)

7 There are 4 biscuits. Billy eats half of them. How many does he eat? 2 (1 mark)

8

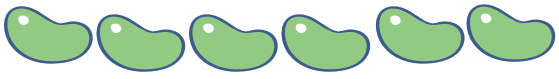

What is $\frac{1}{2}$ of 6 sweets? 3 (1 mark)

9

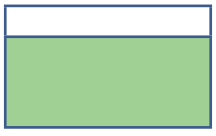

Yes or no? Half of this shape is green.

Yes ☐ No ☑ (1 mark)

10

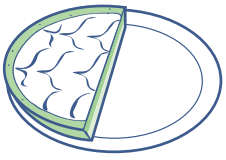

Write a fraction to show how much of the tart has been eaten. $\frac{1}{2}$ (1 mark)