MARK
✓ OR ✗

Q. 46–50 Hidden pictures

In which picture on the right is the picture on the left hidden? Circle the letter.

46

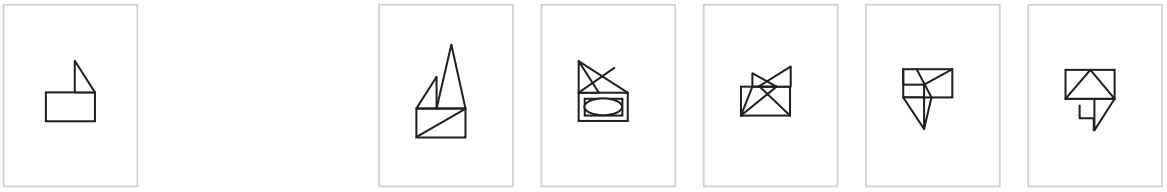

a b c d e

46 ☐

47

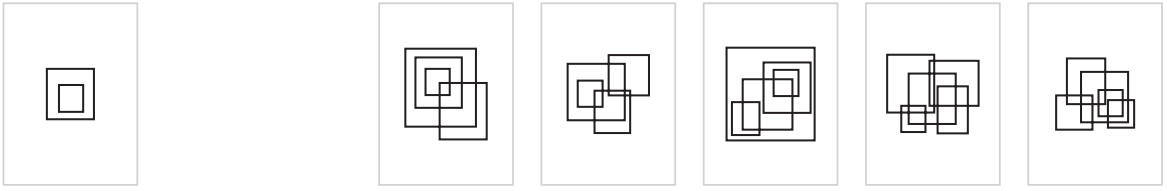

a b c d e

47 ☐

48

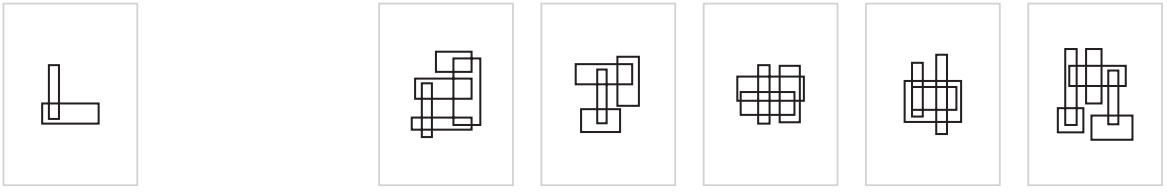

a b c d e

48 ☐

49

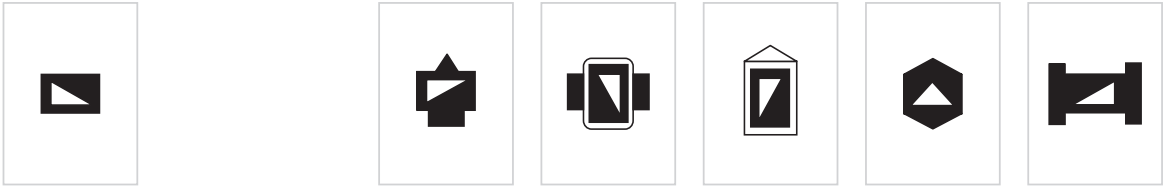

a b c d e

49 ☐

50

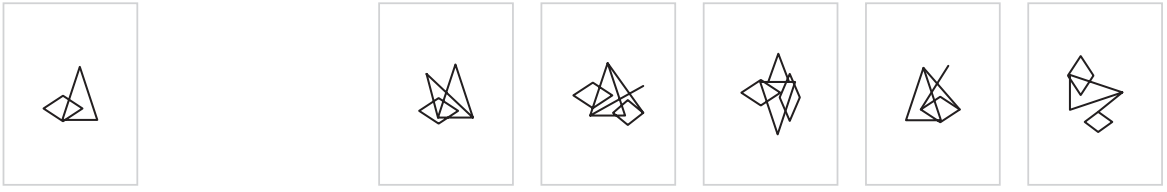

a b c d e

50 ☐

MARK ☐

END OF TEST

PAPER 3 TOTAL MARK ☐