Example questions

Similarities

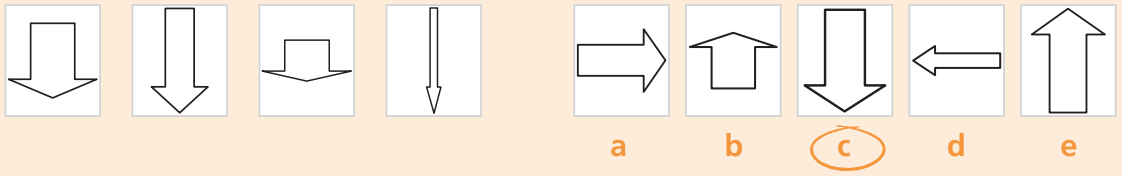

Which picture on the right belongs to the group on the left? Circle the letter.

Example

Analogies

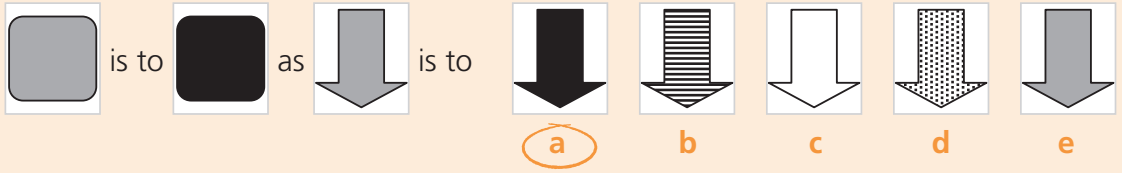

Which of the five pictures on the right goes with the third one to make a pair like the two on the left? Circle the letter.

Example

Matrices

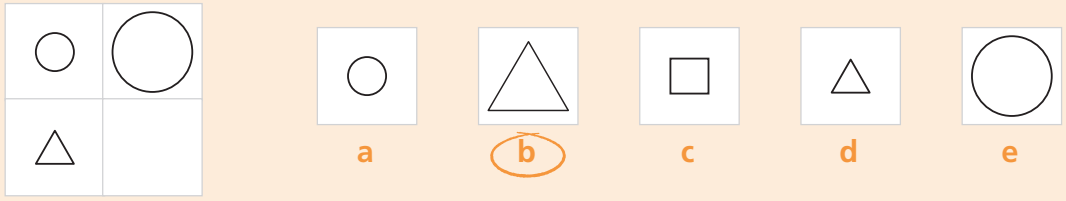

Which picture on the right best fits into the space in the grid? Circle the letter.

Example

Hidden pictures

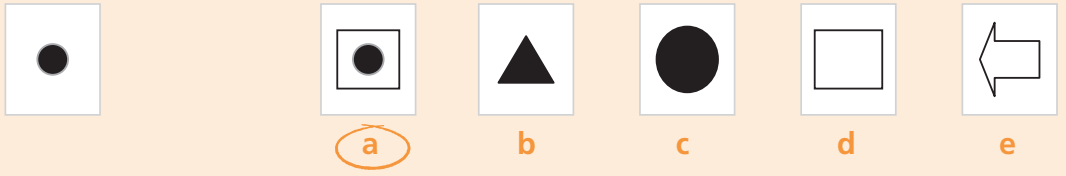

In which picture on the right is the picture on the left hidden? Circle the letter.

Example

Odd ones out

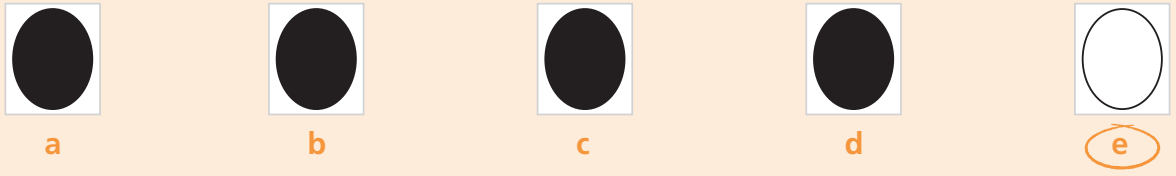

Which picture is the odd one out? Circle the letter.

Example